Atelier cartes à pince

Quel est le nombres de côtés de ce polygone?

A l'école de Barbara

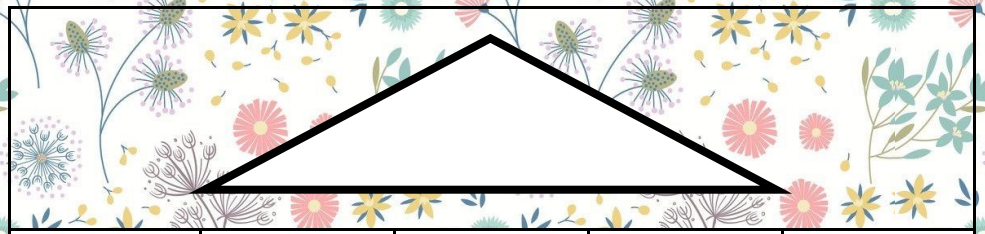

4	5	3	2	7

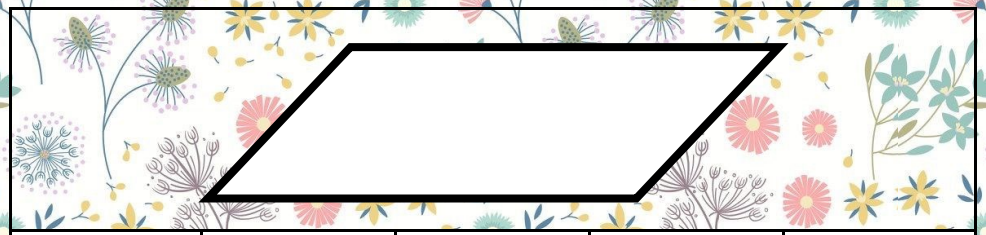

9	5	3	7	4

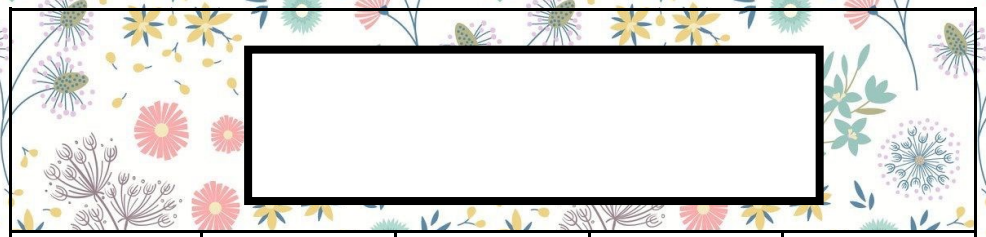

4	5	6	7	8

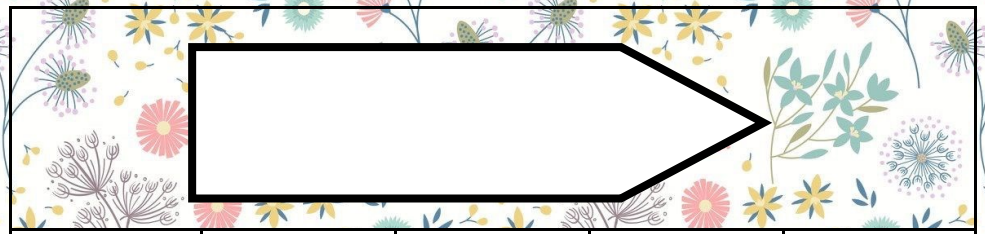

4	5	6	7	8

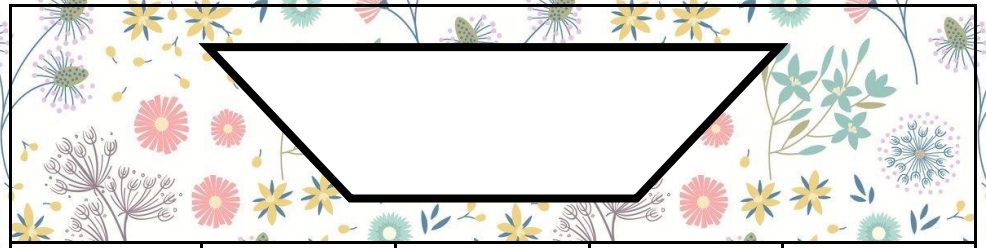

4	5	6	7	8

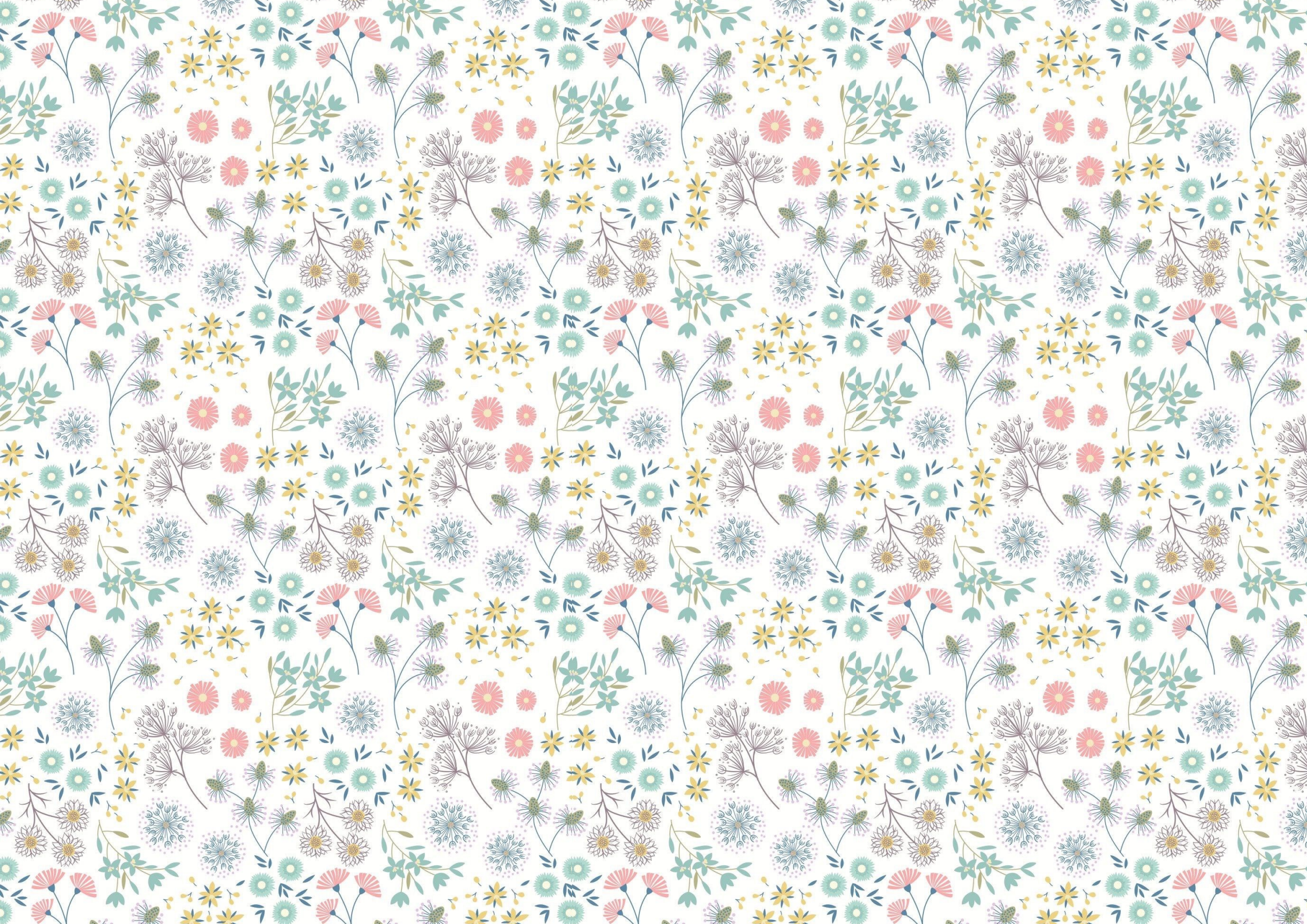

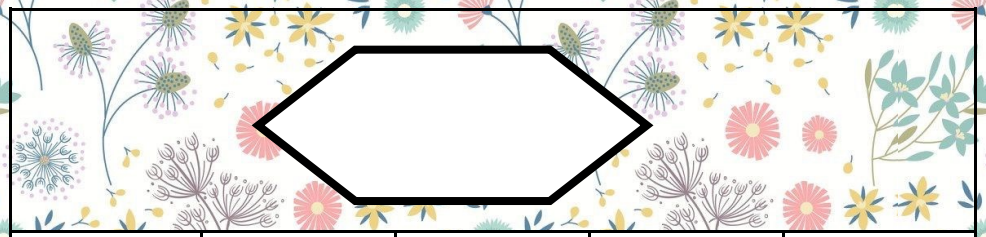

4	5	6	7	8

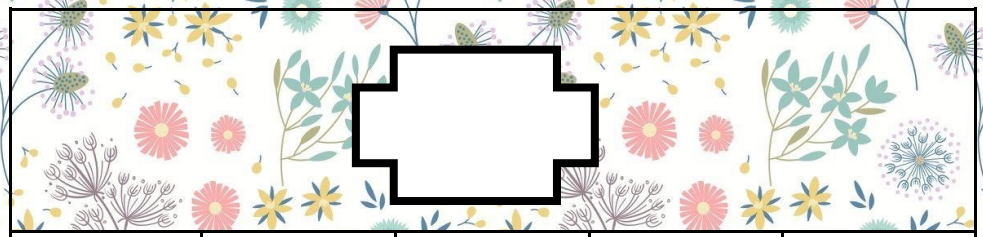

14	12	6	10	9

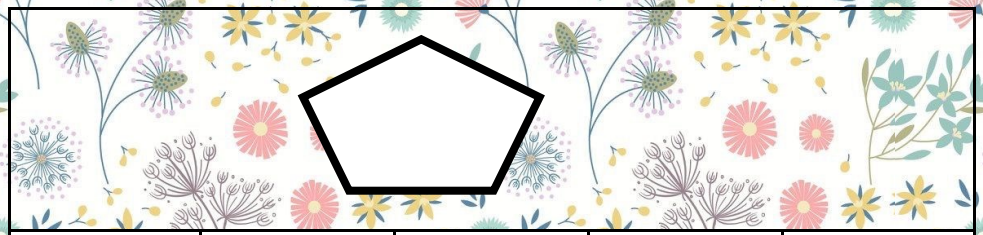

4	5	6	7	8

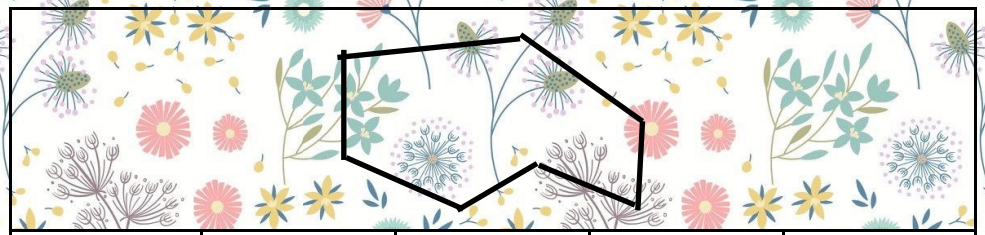

4	5	6	7	8

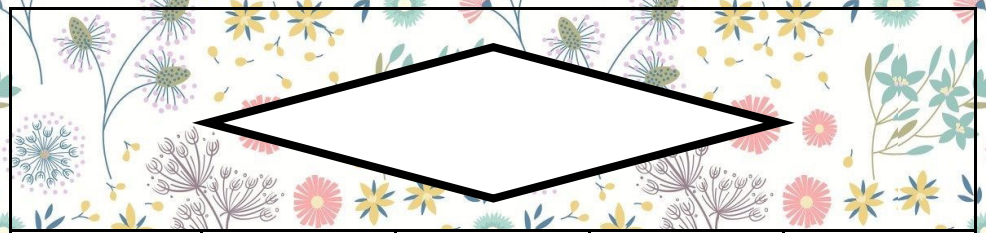

2	5	5	4	3

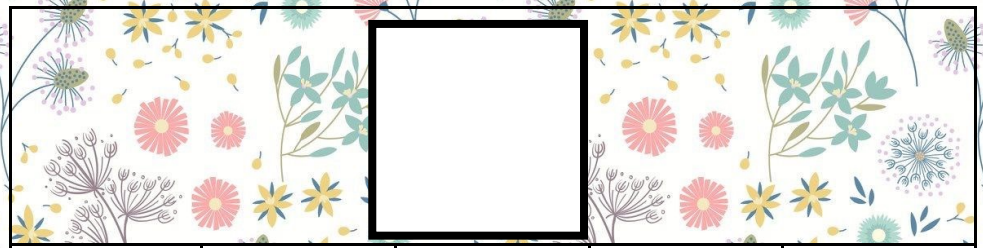

6	5	4	7	2

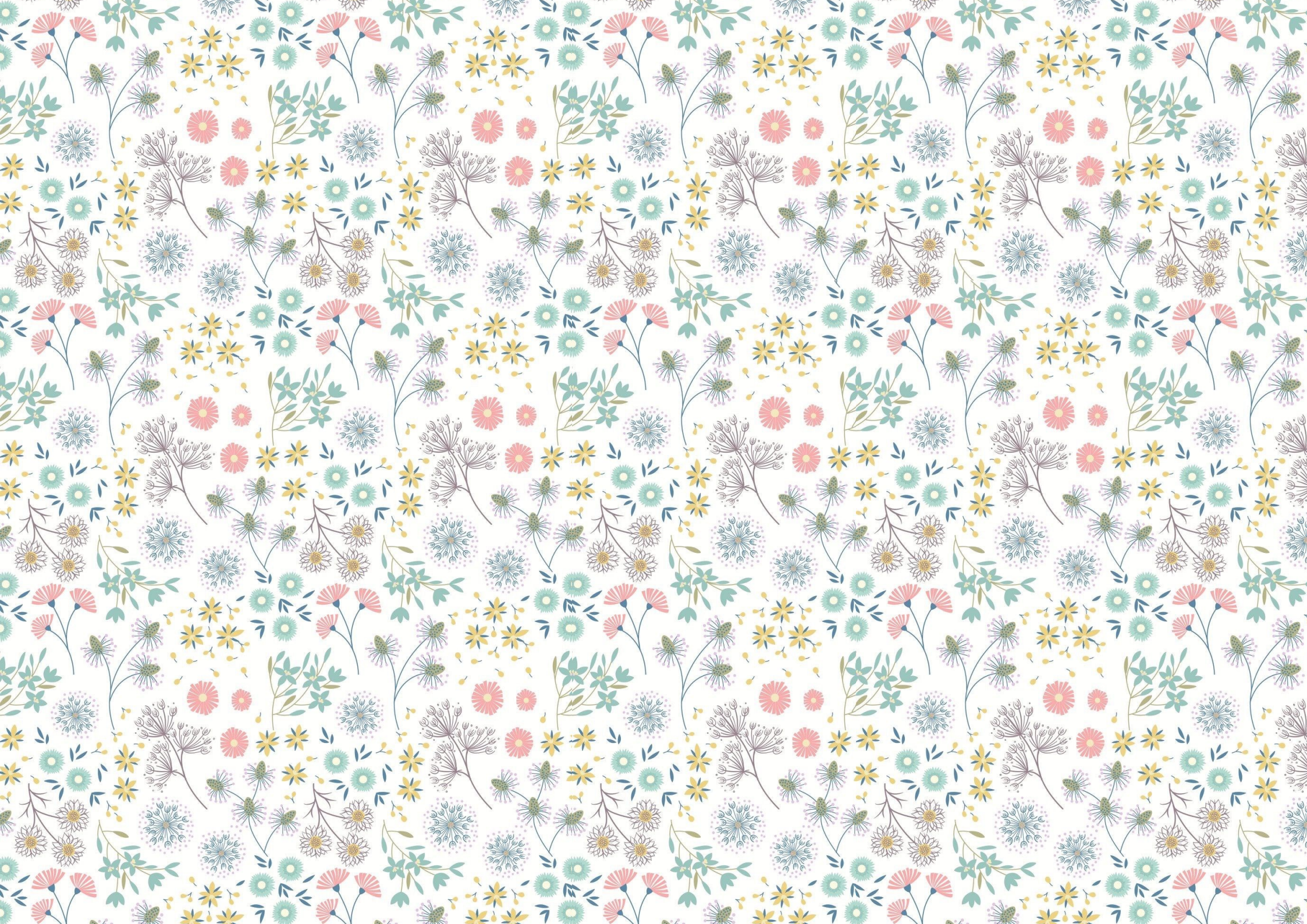

Atelier cartes à pince

Quel est le nombre de côtés de ce polygone?

A l'école de Barbara

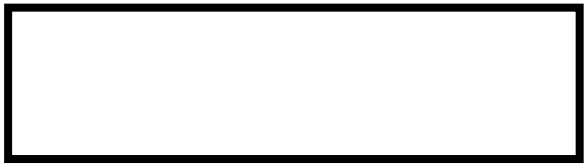

4	5	6	7	8

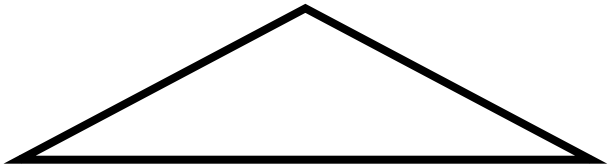

4	5	3	2	7

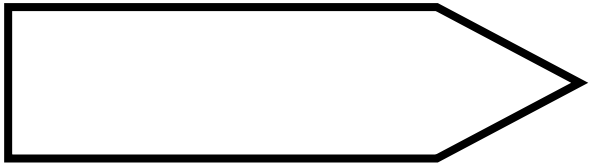

4	5	6	7	8

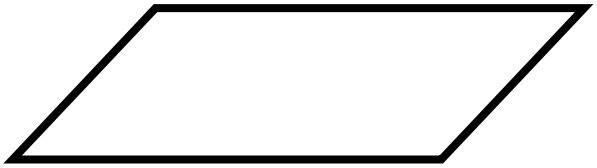

9	5	3	7	4

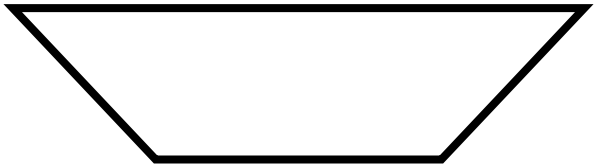

4	5	6	7	8

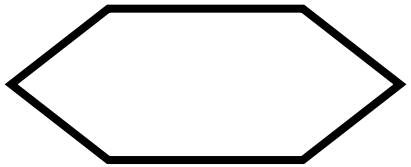

4	5	6	7	8

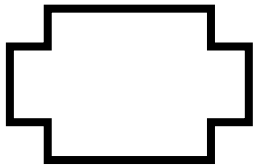

14	12	6	10	9

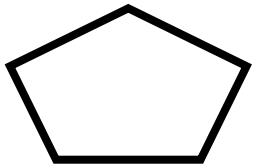

4	5	6	7	8

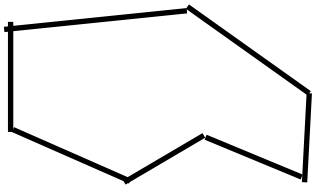

4	5	6	7	8

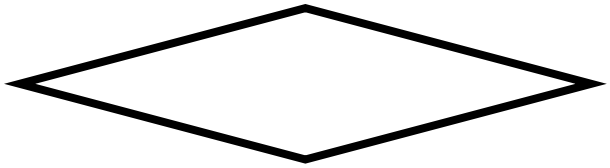

2	5	5	4	3

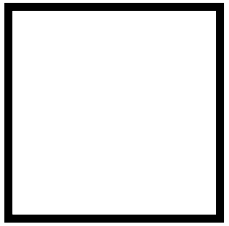

6	5	4	7	2